



PAROLE + SEGNI + NUMERI = PROBLEMI

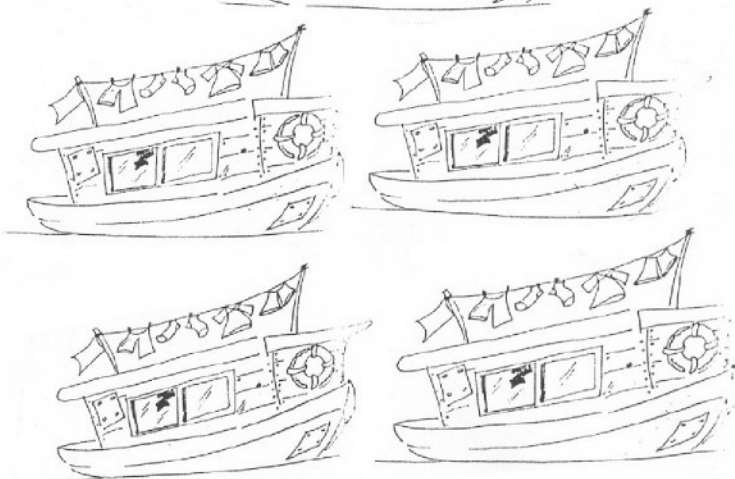
Scrivi accanto ai disegni e rispondi alle domande



_____ Pescherecci



_____ Bagnarole



Quante bagnarole? _____

Quanti pescherecci? _____

Quante barche in tutto? _____